L.O. To solve time word problems.

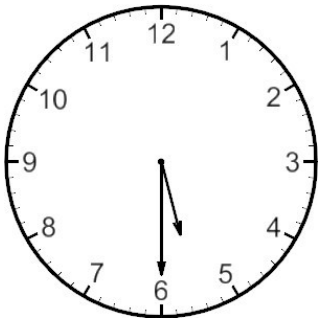

This was the time when Beth set off to the park.

She returned home **40 minutes** later.

What was the time when she got home?

It takes Mr Smith **half an hour** to drive from home to school.

He **arrives** at school at **8:10**.

At what time did he **leave home**?

Marcus **leaves** school at **3:40**.

He gets home at **4:05**.

How many minutes does it take him to get home?

minutes

Here are the times of some television programmes on BBC1.

9:00	News
9:20	Weather
9:25	The Simpsons
9:55	Film - Star Wars
11:10	Match of the Day
11:50	Cartoons

Adam turns on the television at **half past nine**.

What is on at that time?

The cartoons last for **25 minutes**. At what time do they end?

Which programme is on at **quarter to twelve?**

How many minutes long is Star Wars?

minutes

To solve time word problems.

Teacher's notes

Answers:

1) 5:10 2) 7:40 3) 25 4) The Simpsons 5) 12:15 6) Match of the Day 7) 75 minutes

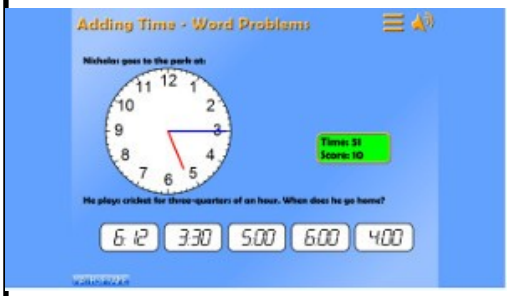

Useful interactive games to teach the skills needed for solving time word problems.

http://mathsframe.co.uk/en/resources/resource/118/adding_time_word_problems

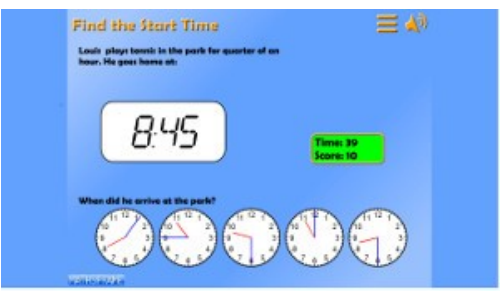

Solve problems involving adding time to the time shown on the clock (use either analogue or digital)

http://mathsframe.co.uk/en/resources/resource/119/find_the_start_time

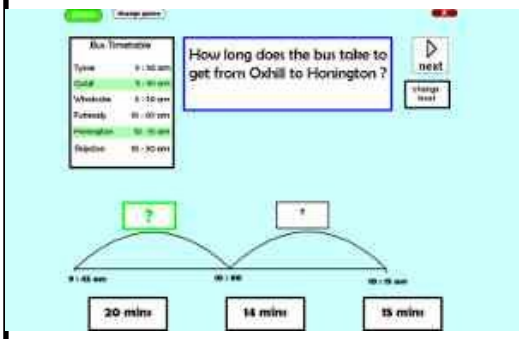

Subtract an interval of time from the given clock to find when an event started

http://mathsframe.co.uk/en/resources/resource/24/timetable

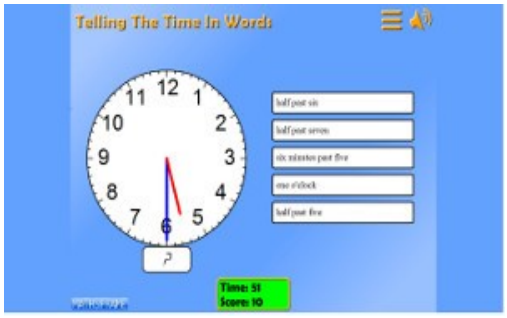

Find the difference between two times by jumping on a time line.

http://mathsframe.co.uk/en/resources/resource/117/telling_the_time_in_words

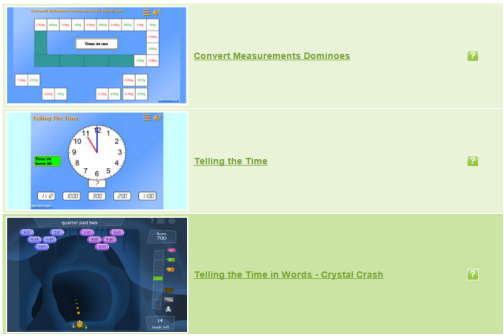

Read the clock and tell the time in words.

http://mathsframe.co.uk/en/resources/category/23/measuring_and_time

A wide variety of interactive games that involve telling the time.