Aliens Love Underpants
Subtraction up to 10

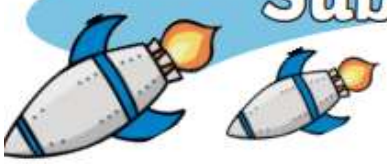

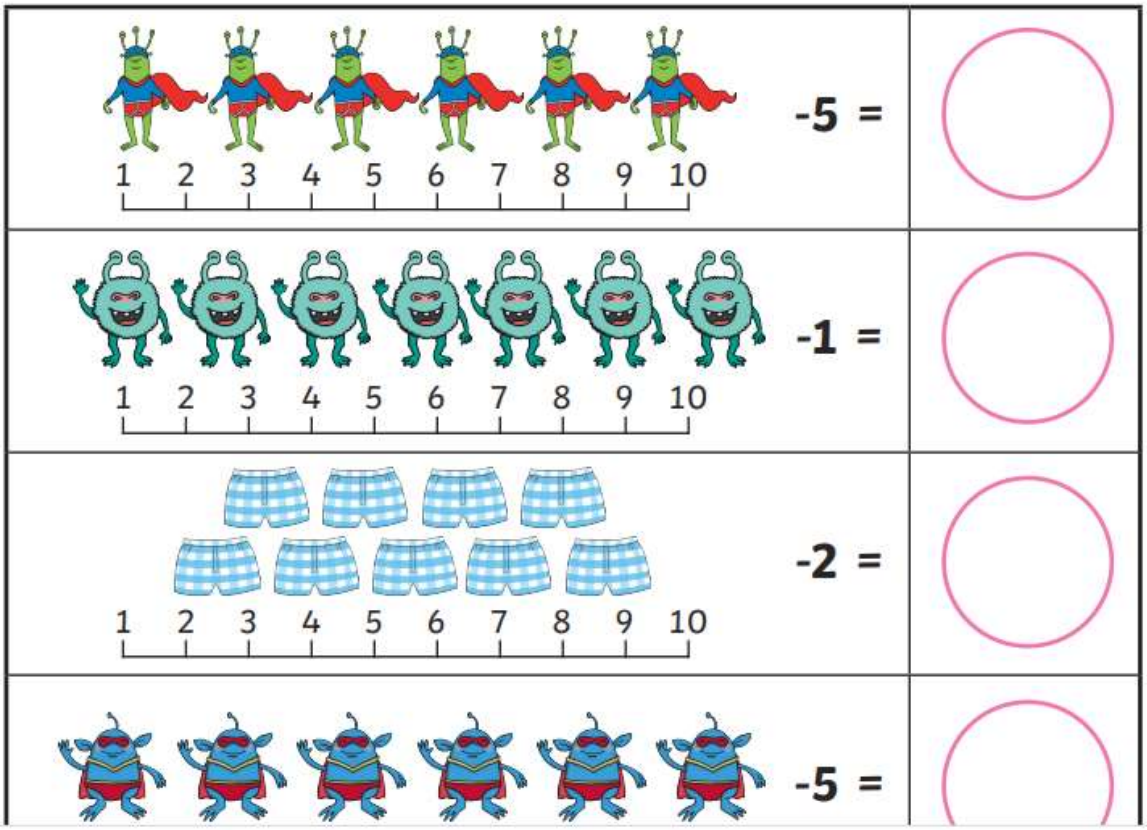

Count the aliens. Then take away the number to get the answer.

Use objects to help you.