F2 Home Learning

Shape, Space and Measure

27th April 2020:

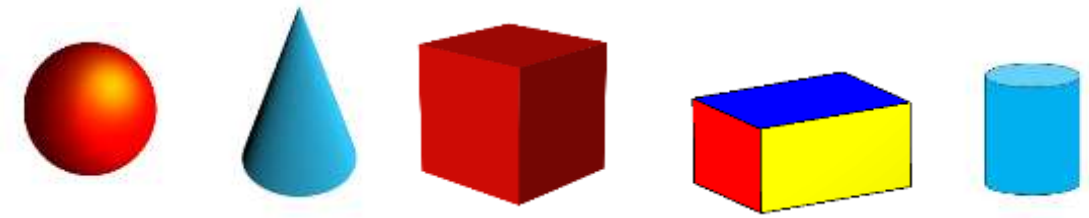

Go on a 3D shape hunt around your home to see if you can find objects that are the same shape as a;

sphere cone cube cuboid cylinder.

Record how many you find. Which was the most popular shape?

28th April 2020:

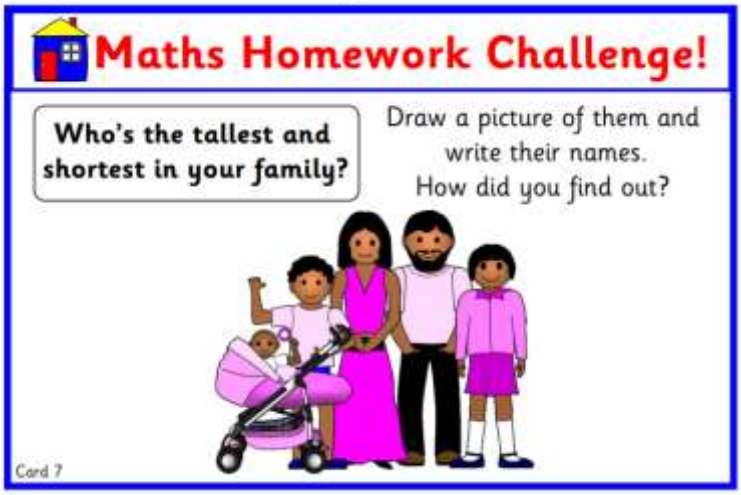

Can you explain your answers for example "My dad is the tallest because..."

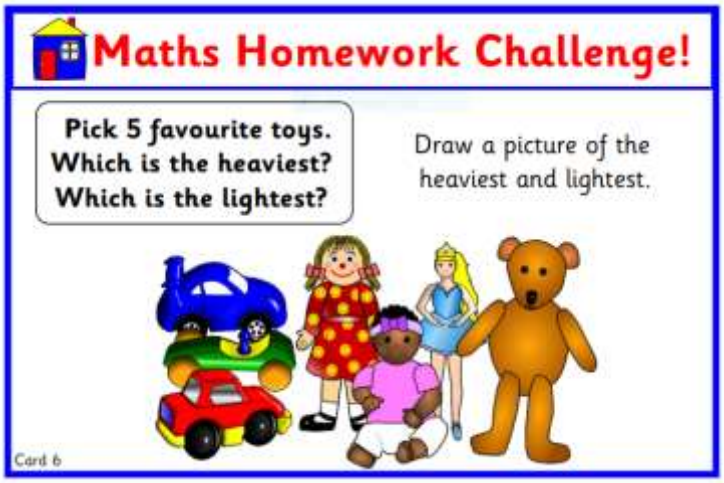

Can you explain your answers for example "My teddy is the lightest because..."

1st May 2020:

Maths Homework Challenge!

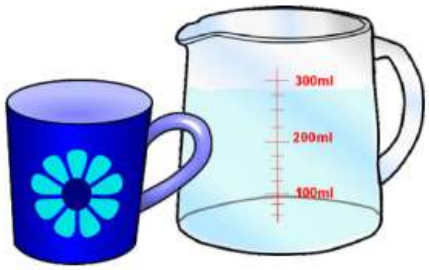

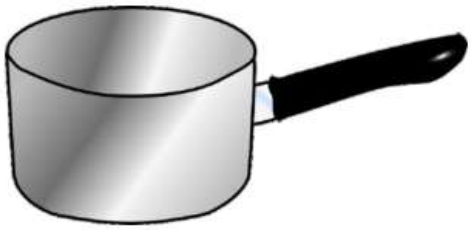

How many mugs of water does it take to fill a pan?

Then guess how many *jugs* will fill a pan.
Write down your guess and then count.
Did you guess right?
How many more mugs were needed?

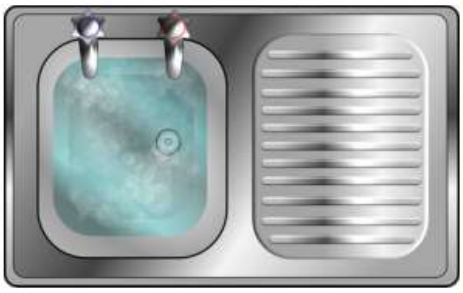

Card 9

Maths Homework Challenge!

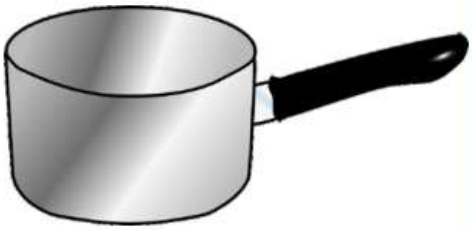

How many pans of water does it take to fill the sink?

Then guess how many *jugs* will fill the sink.
Write down your guess and then count.
Did you guess right?
Did you need more or less jugs
to fill the sink?

Card 16